# Missing Numbers

Fill in the missing numbers

Name_____ Date_____

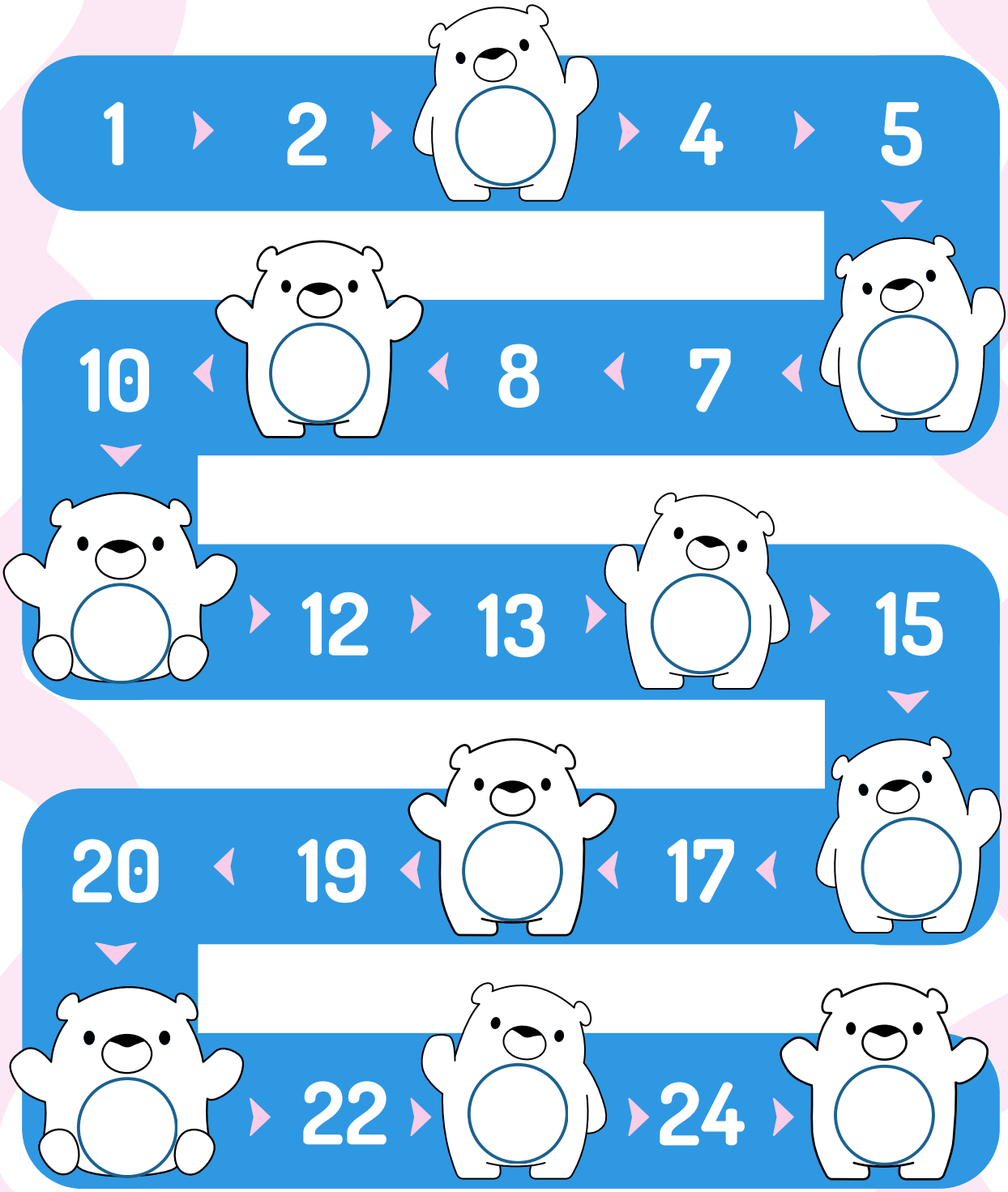


JOYFUL PALETTE

joyful-palette.com